N5

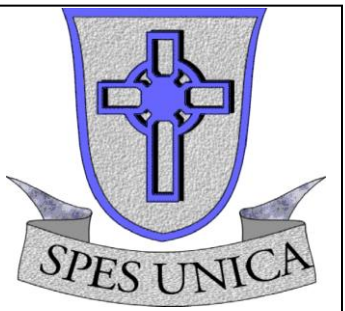

Holy Cross High

Graphic Communication

Fore name

Surname

Total Marks 50

Attempt all questions.

All dimensions in mm.

All technical sketches and drawings use third angle projection.

You may use rulers, compasses or trammels for measuring.

Use **Black** or **Blue** ink.

Before leaving the examination room you must hand this booklet to the invigilator.
If you do not you may loose all marks for this paper.

Total marks scored in this exam

MARKS

Do not write in this margin

1.

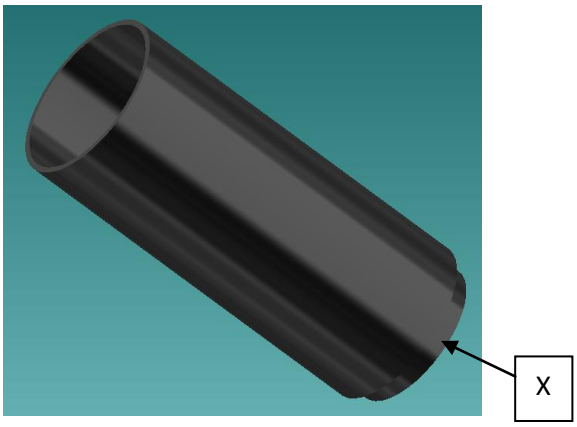

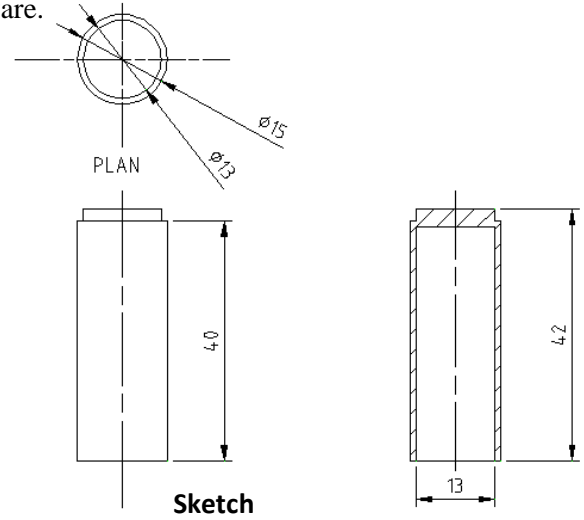

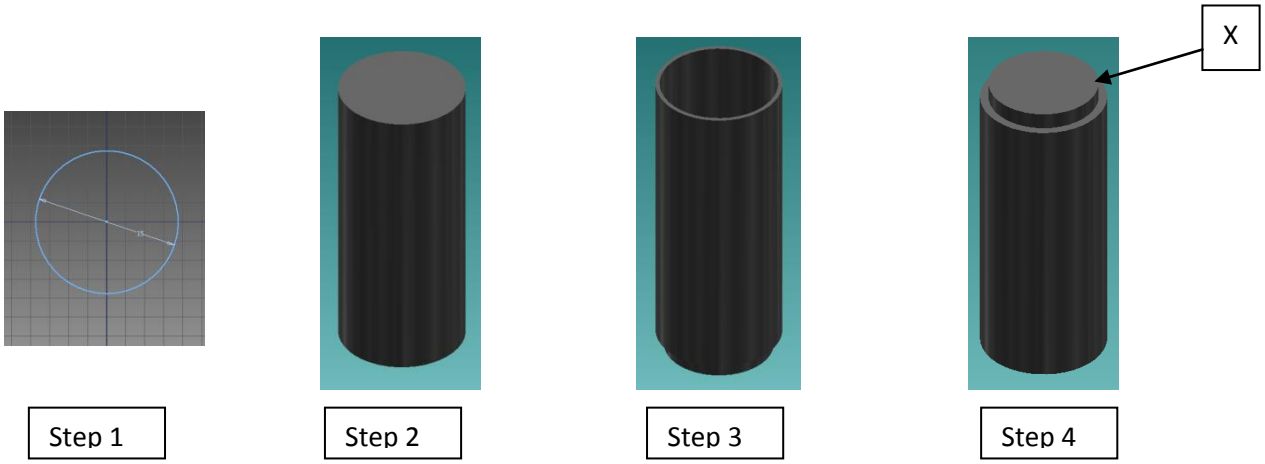

The top of a board marker, the sketch from which it was created and the steps used in its creation are shown below. It was created using 3D modelling software.

The first step in creating the model was to draw a circle of Ø 15 in sketch mode.
Answer the following questions about the next steps using the sizes from the above **sketch**.

(a) State the correct modelling technique and size used to go from **step 1** to **step 2**.

Technique _____

Size used _____ **2**

(b) State the correct modelling technique used to go from **step 2** to **step 3**. _____ **1**

(c) In the completed model describe how you would add the raised feature shown at X and in **step 4** above. *You may use sketches to aid your description.* **3**

_____

_____

_____

_____

_____

_____

_____

_____

MARKS

Do not write in this margin

(d) The model of the body of the pen was created from the profile shown below.

model

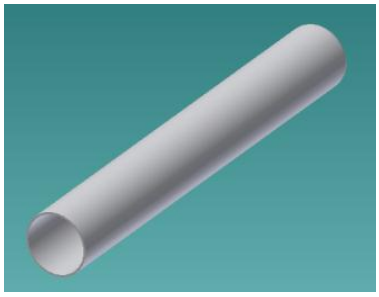

profile

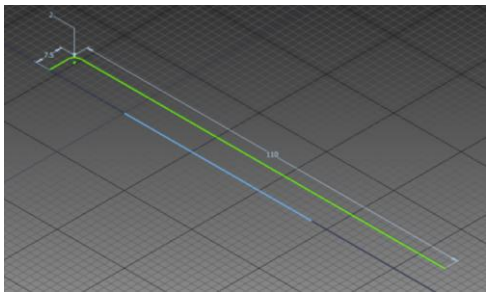

State the modelling technique used to create the body of the pen._____ 1

(e)

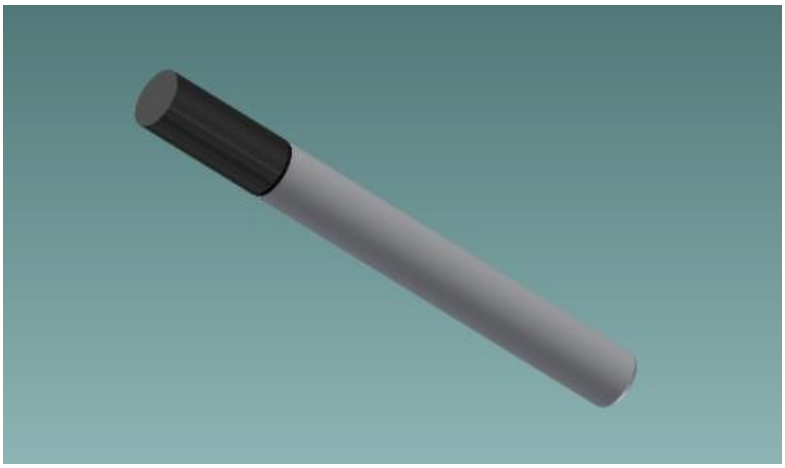

After the body was created, the top and other parts were created. These were then brought together as the model shown below.

State the name given to this type of model. _____ 1

(f)

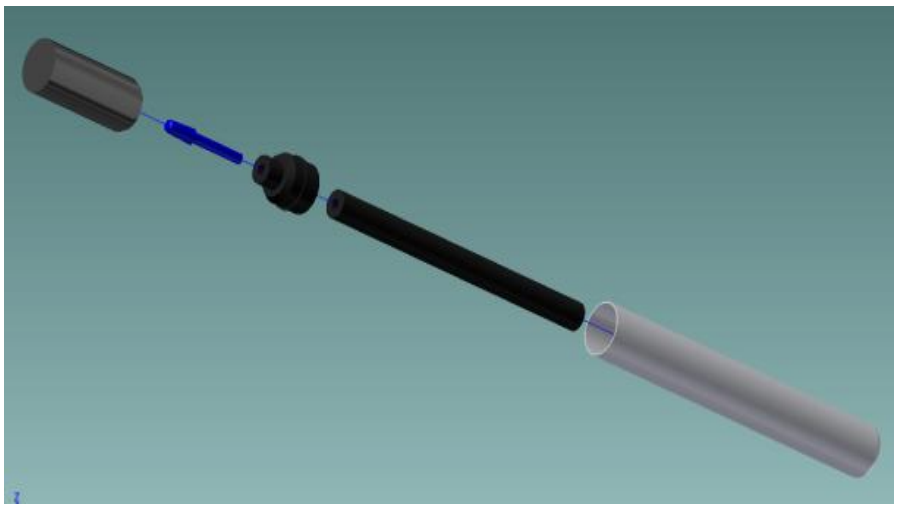

It was decided that there would need to be a sales presentation created in order to market the pen.

The model below was created to be used in this presentation.

State the name given to this type of model. _____ 1

MARKS

Do not write in this margin

(g)

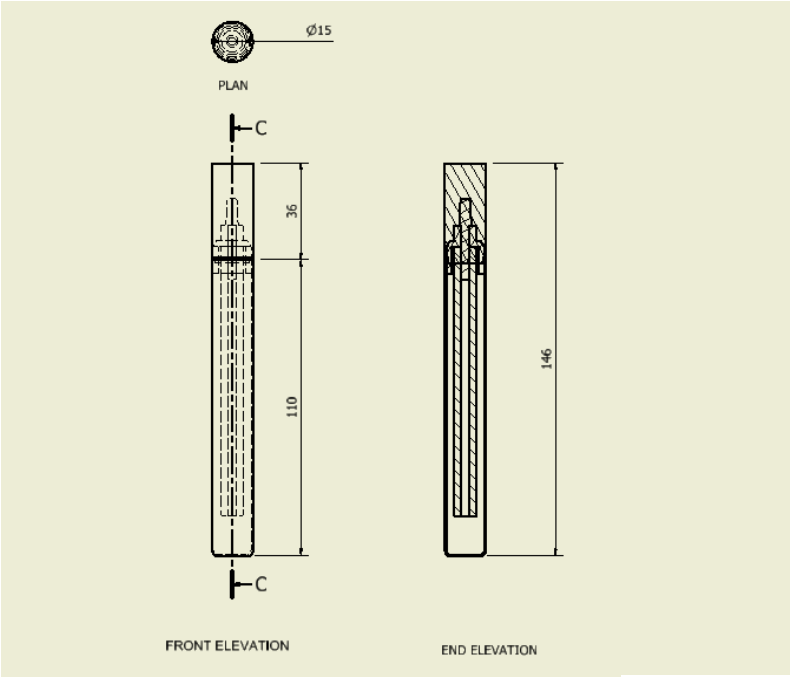

State the name given to the type of drawings shown below._____ 1

(h)

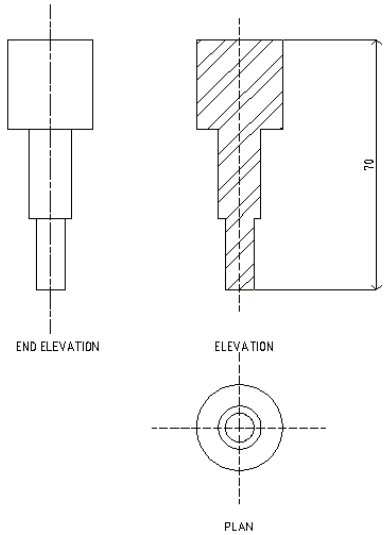

When producing CAD work for your course it should have correct conventions and be in 3rd Angle orthographic projection.

Drawing A has many mistakes

State four errors contained in this attempt at producing such a drawing.

Drawing A

(i)_____

_____

(ii) _____

_____

(iii) _____

_____

(iv)_____ 4

Total Marks 14

2. Study the drawings shown below and answer the following questions. **MARKS**

Do not write in this margin

(a)

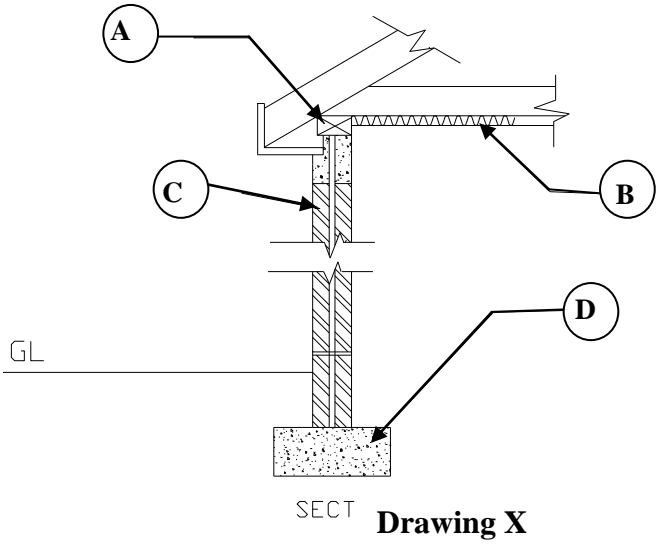

Identify the symbols **A, B, C** and **D** on **Drawing X**

A……

B……

C……

D…… 4

Drawing X

(b)

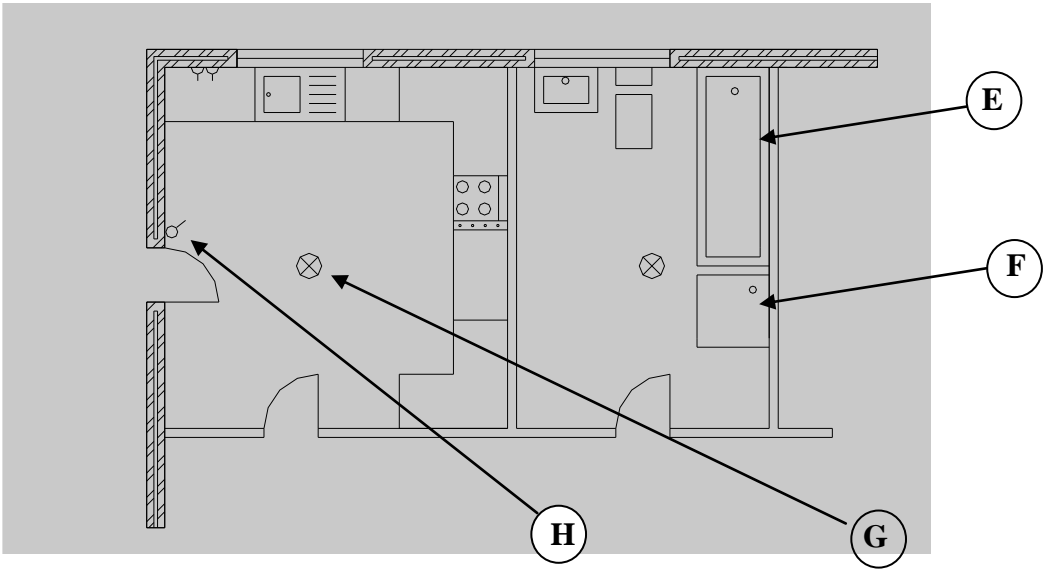

Identify the symbols **E, F, G** and **H** on **plan Y**

E……

F……

G……

H…… 4

Plan Y

(c) Symbols like the ones above are drawn using BSi conventions. **MARKS**

Do not write in this margin

(i) State one advantage of using BSi conventions when producing drawings.

Advantage _____

_____ 1

These symbols can also be stored as part of a CAD library.

(ii) State one advantage of using a CAD library.

Advantage _____

_____ 1

(iii) Plan Y on the previous page is known as a Floor Plan.

State the names of two other types of plan used in the building industry

Plan _____

Plan _____ 2

(iv) State a scale that could be used on a plan like this

Scale _____ 1

Total Marks 13

3.

MARKS

Do not write in this margin

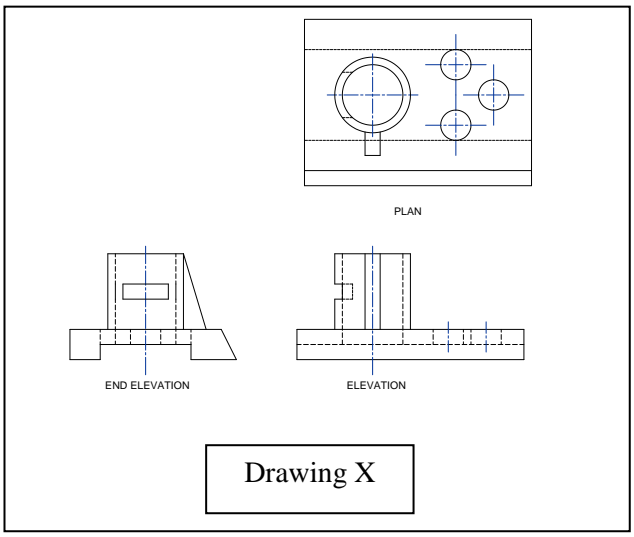

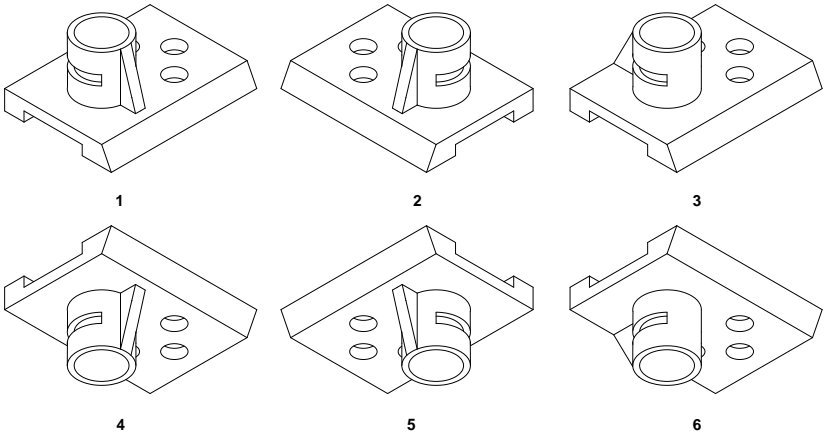

a) State which two of the pictorials 1to 6 above represent the bracket shown in **Drawing X**.

Answer 1_____

Answer 2_____ 2

b) State the name given to the types of pictorial shown above.

Answer_____ 1

c) State the names of two other types of pictorial that could have been used to draw the bracket

1_____ 2_____ 2

d)

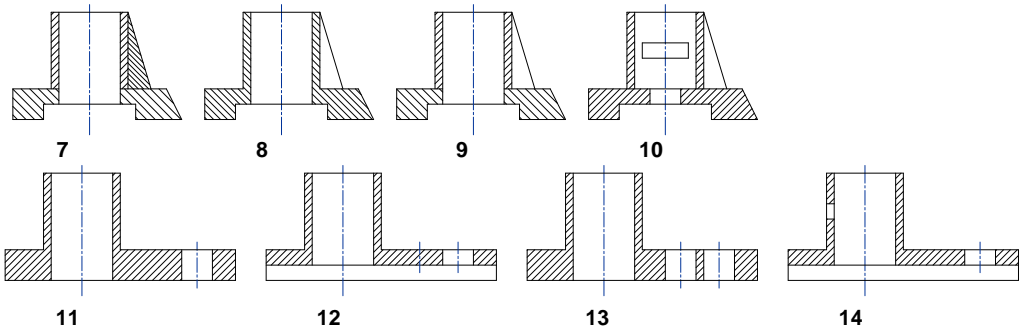

Eight sectional views 7 to 14 are given below

MARKS

Do not write in this margin

State which two are correct sections of the bracket.

Answer 1_____

Answer 2 _____ 2

Total Marks 7

MARKS

Do not write in this margin

4.

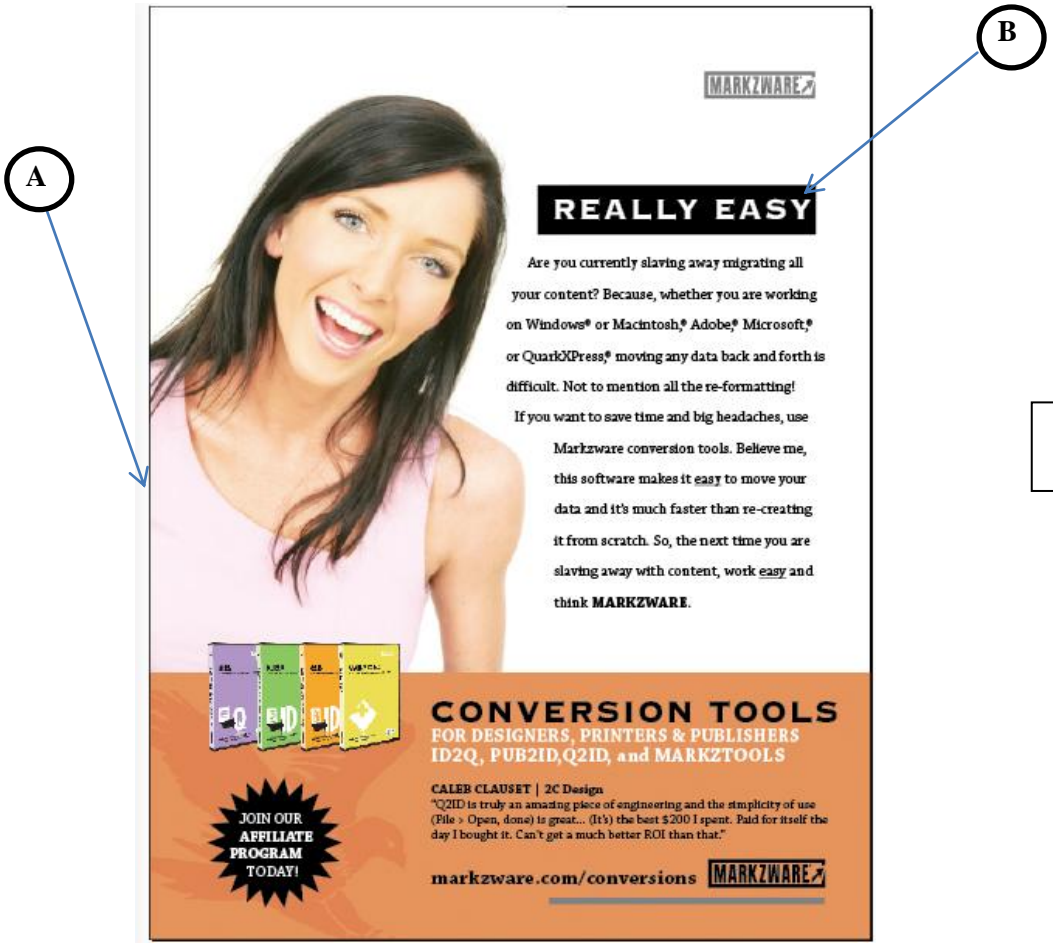

Document 1

The two different documents shown below were produced using DTP software

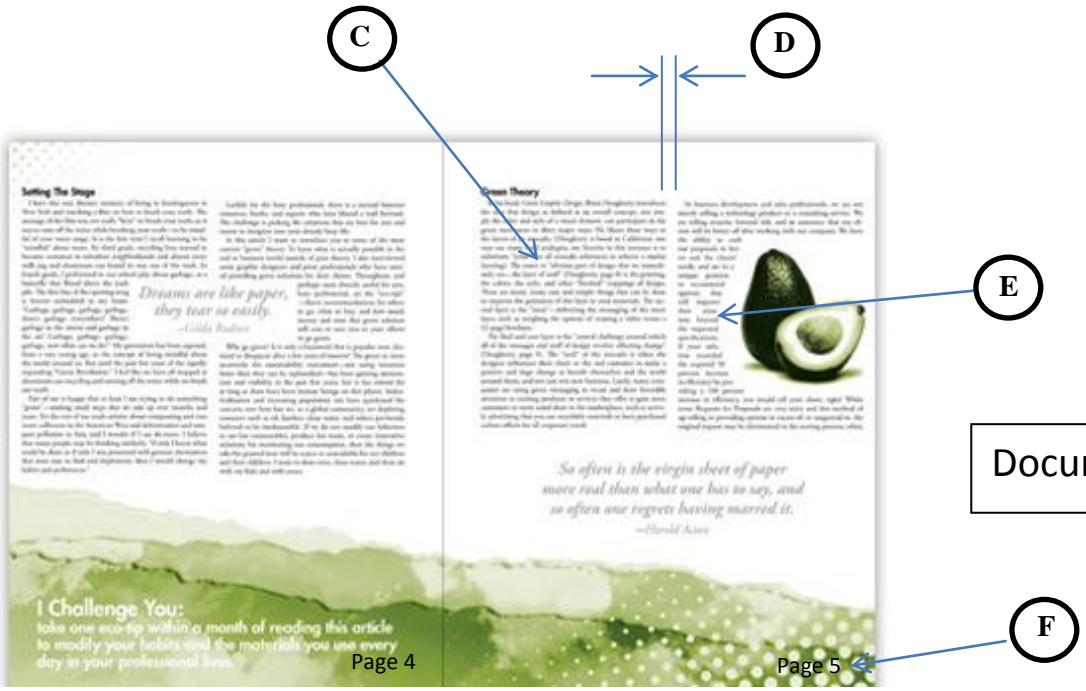

Document 2

MARKS

Do not write in this margin

(a) State the DTP term for each of the features A-F shown on documents 1 & 2

A_____ **B**_____

C_____ **D**_____

E_____ **F**_____ **6**

(b) When designing DTP documents you should think about the principles for an effective display.

(i) State one way in which **contrast** has been used in **Document1**

_____

_____ **1**

(ii) State how **Dominance** has been used in **Document1**

_____

_____ **1**

Total Marks 8

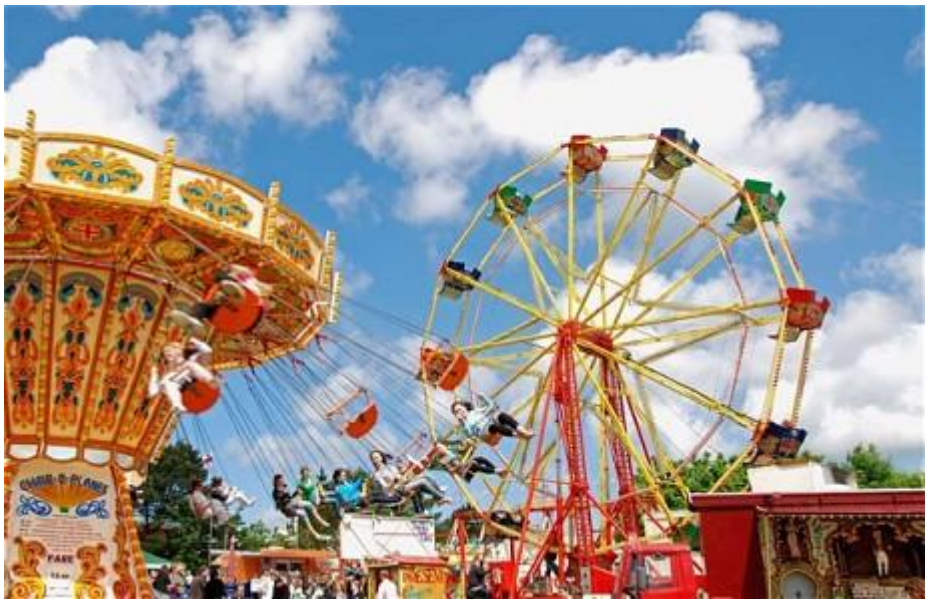

5 (a) A new fairground attraction should be bright and highly visible with lots of contrast.

MARKS

Do not write in this margin

Red was chosen as one of the colours, state two colours that could be used with red to create this scheme.

Colour _____ Colour _____ 2

(b) A new public library should create a sense of peace and harmony.

Green was chosen as one of the colours, state two colours that could be used with green to create a scheme

Colour _____ Colour _____ 2

(c) State the effect of decorating a room in an advancing colour.

Effect _____

_____ 1

(d) State the effect of decorating a room in a receding colour.

Effect_____

_____ 1

(e) State one advancing and one receding colour that could have been used for the room.

Advancing_____ Receding_____ 2

Total Marks 8